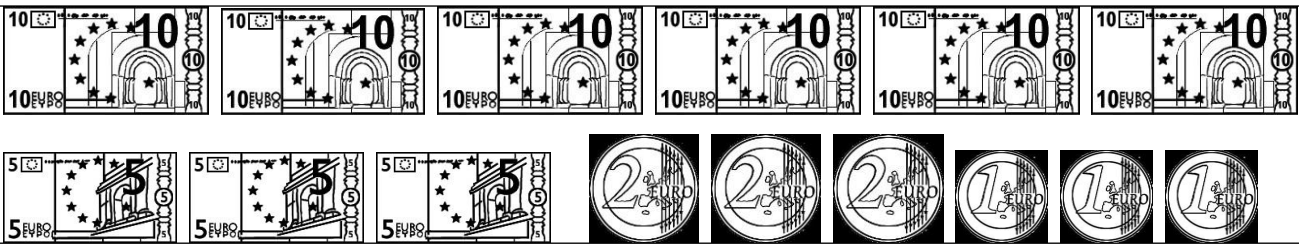


Mathématiques CE1 : La monnaie


Colorie les billets et pièces nécessaires pour atteindre la somme donnée :

62 €




62 € is composed of 6 ten Euro banknotes, 2 five Euro banknotes, 3 two Euro coins, and 2 one Euro coins.

59 €




59 € is composed of 5 ten Euro banknotes, 4 five Euro banknotes, 3 two Euro coins, and 3 one Euro coins.

35 €




35 € is composed of 3 ten Euro banknotes, 5 five Euro banknotes, 3 two Euro coins, and 2 one Euro coins.

43 €



43 € is composed of 4 ten Euro banknotes, 3 five Euro banknotes, 3 two Euro coins, and 3 one Euro coins.

71 €



71 € is composed of 7 ten Euro banknotes, 1 five Euro banknote, 3 two Euro coins, and 2 one Euro coins.

Ecris la somme qui se trouve sans chacun des cadres :

