?

## Complète.

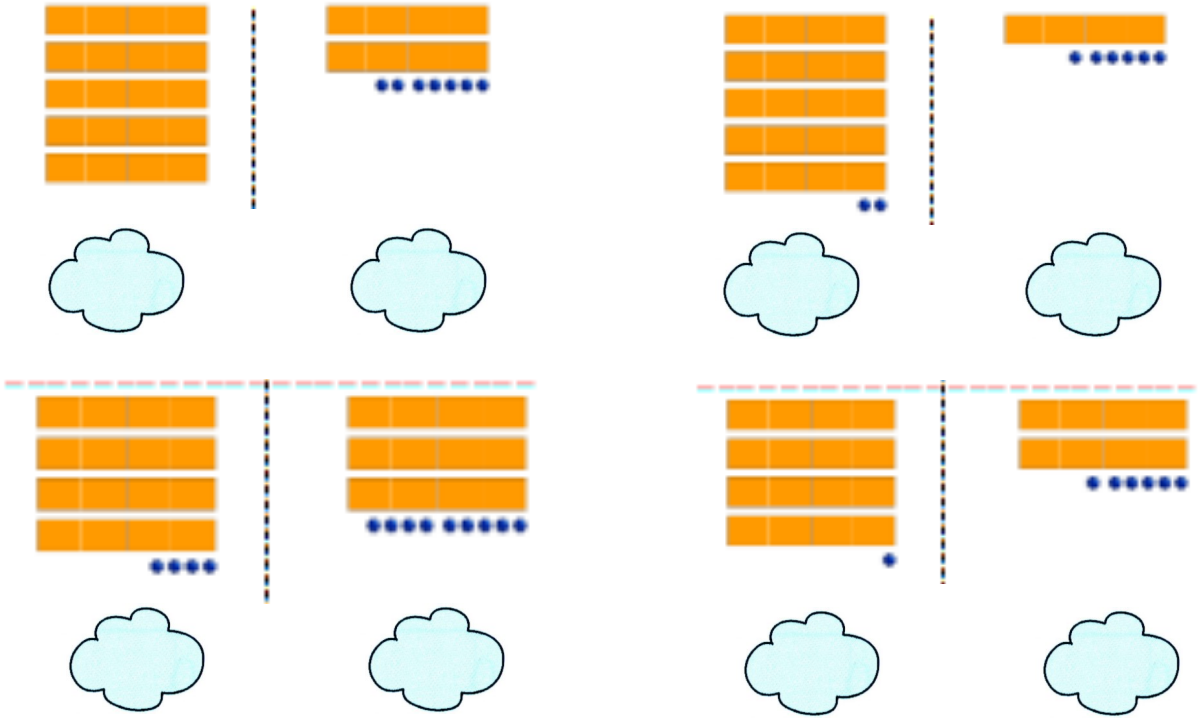

## Combien à Dédé ?

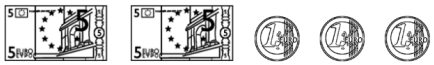

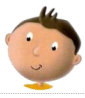

Calcul : .....

Dédé a euros.

## Combien a Patti ?

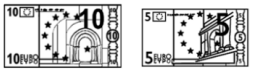

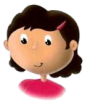

Calcul : .....

Patti a euros.

C'est _____ qui a le plus d'argent.

## Calcule

10+ 5 +2 +3 =

10 + 5 + 2 + 2 =

5 + 5 +1 +2 =

10 + 3 +2 +1 =