Dis la formule magique :

Quel alpha a pu passer dans le tunnel ?

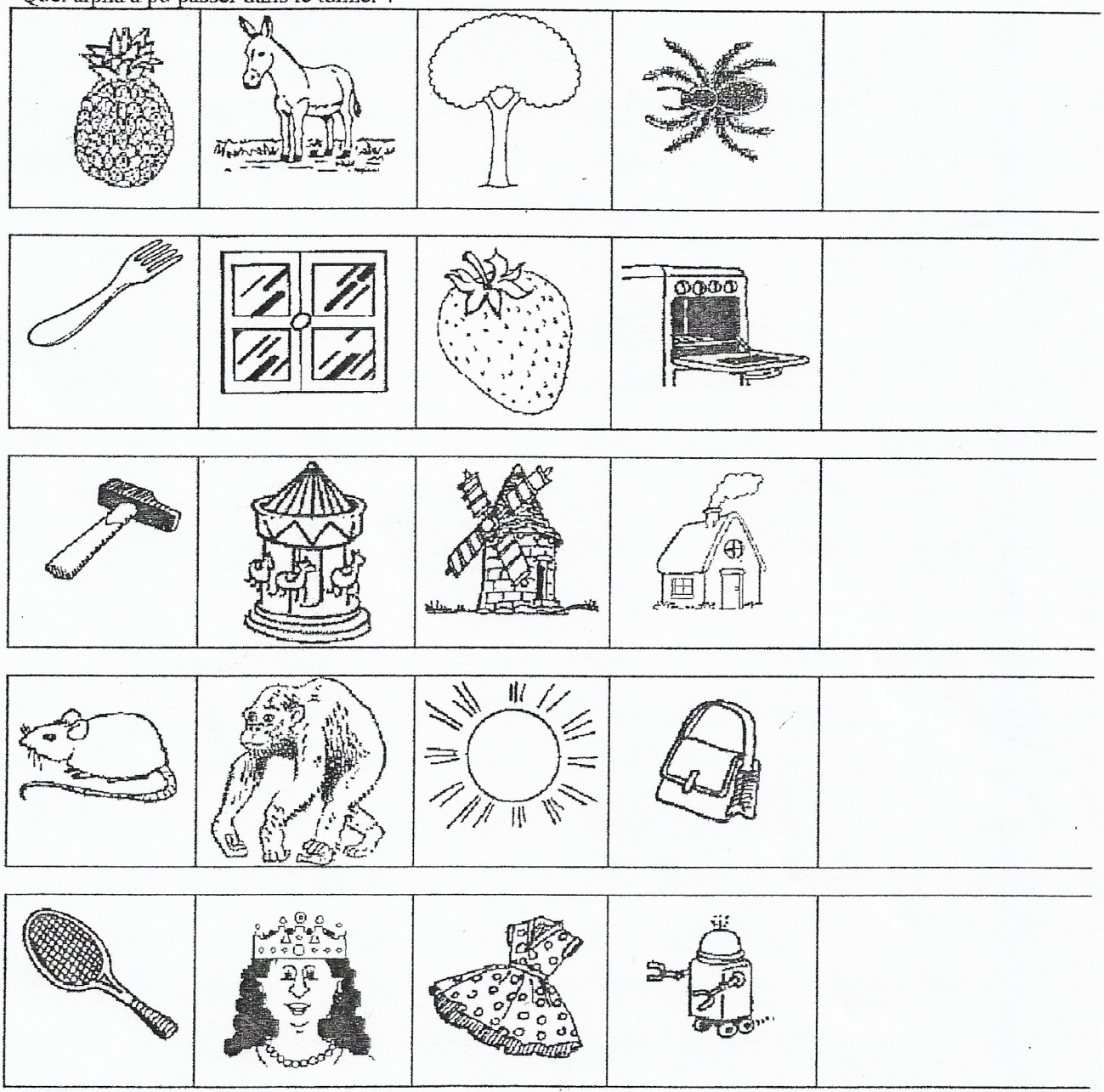

Réponses

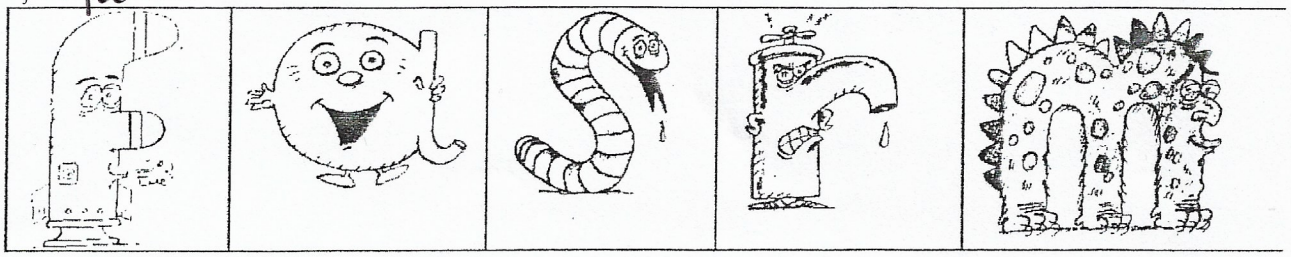